Esercizi

- Indicare il nome delle seguenti pause.

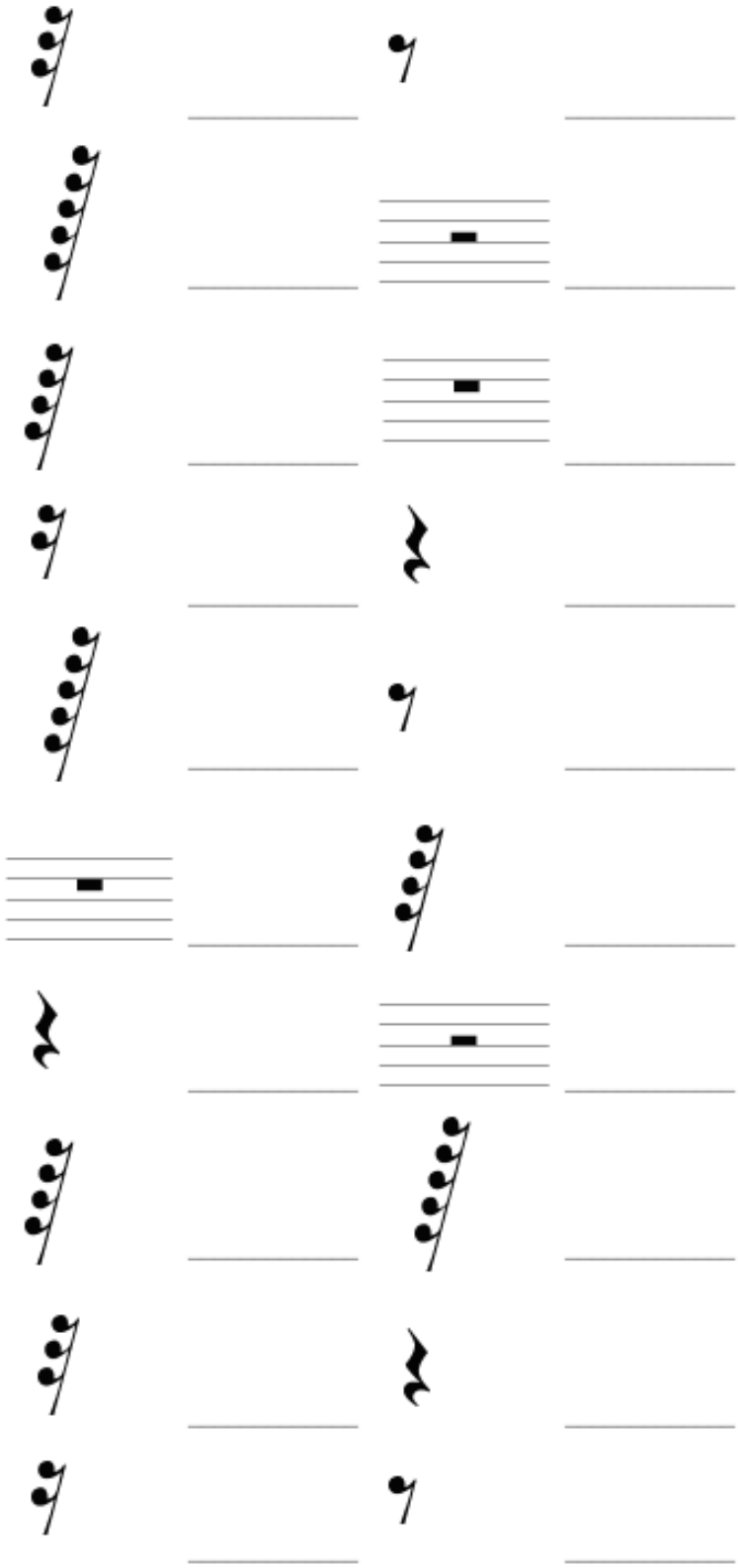

- Scrivere invece ora il valore frazionario delle pause.

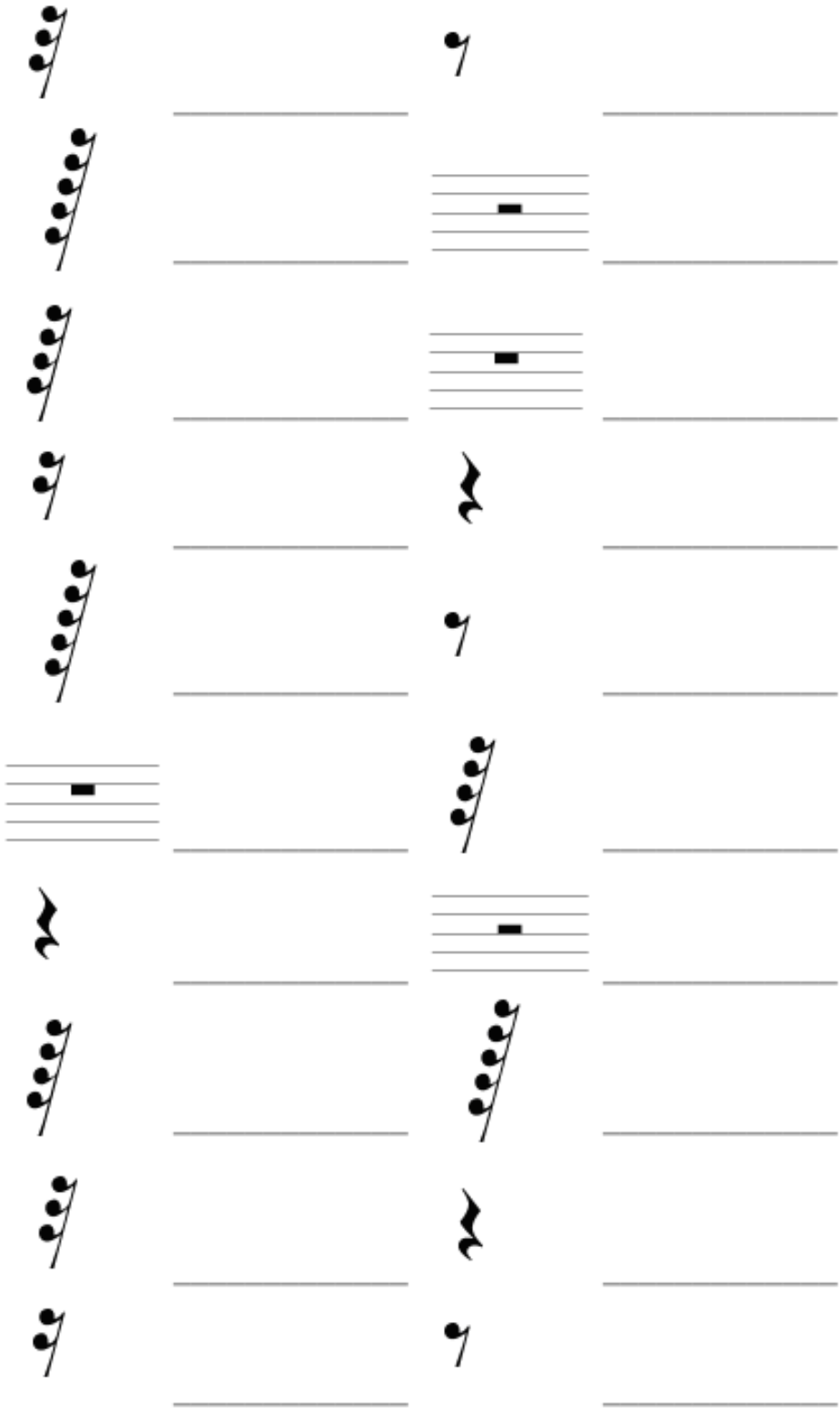